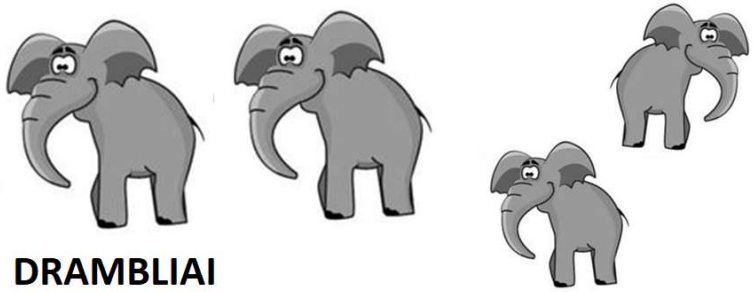

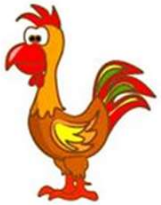

DRAMBLIAI

1	4	3

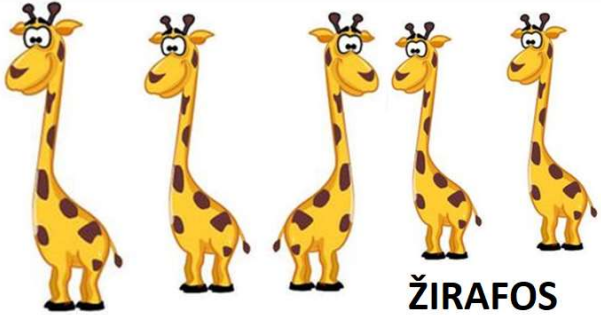

GAIDYS

1	4	3

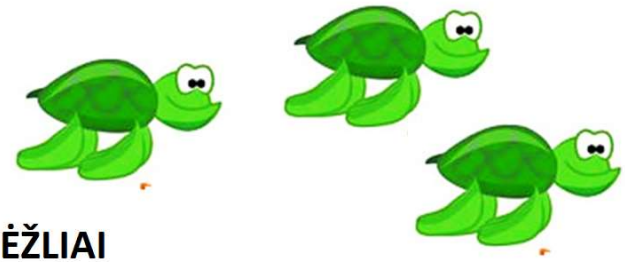

ŽIRAFOS

5	4	3

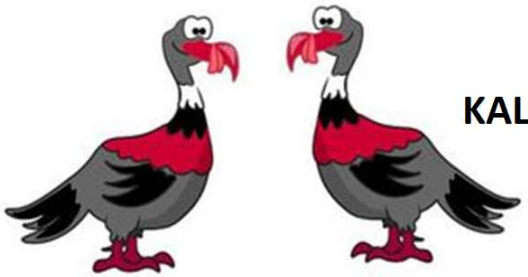

VĖŽLIAI

1	4	3

KIEK GYVŪNŲ MATAI?

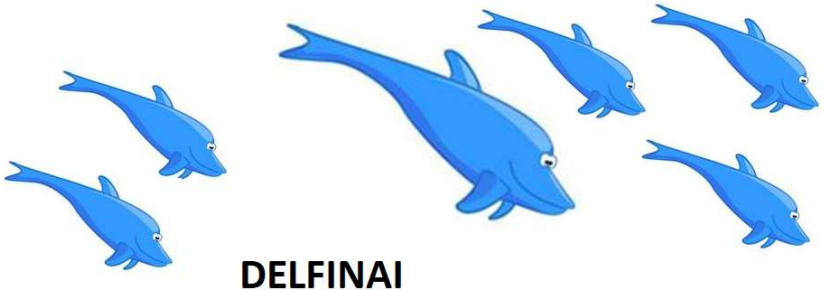

KALAKUTAI

2	4	6

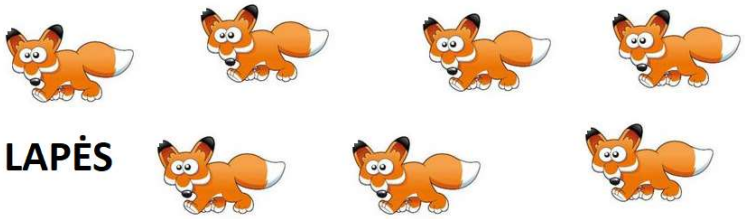

DELFINAI

6	4	3

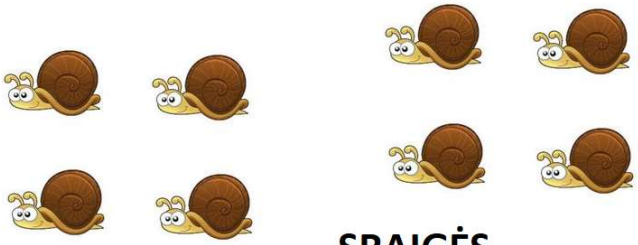

LAPĖS

5	7	3

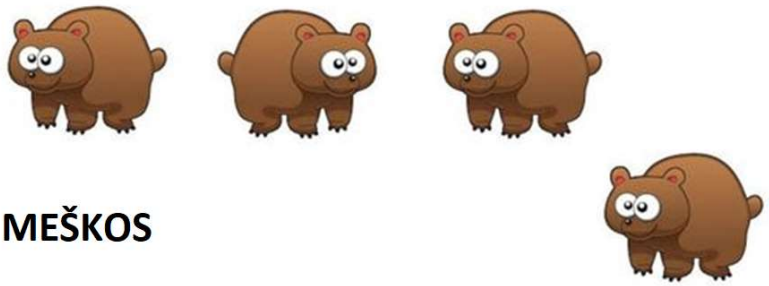

SRAIGĖS

1	7	8

KIEK GYVŪNŲ MATAI?

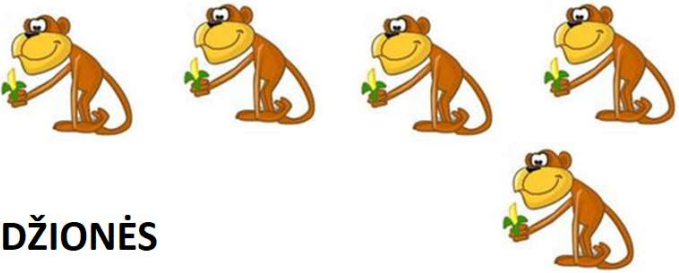

MEŠKOS

2	4	6

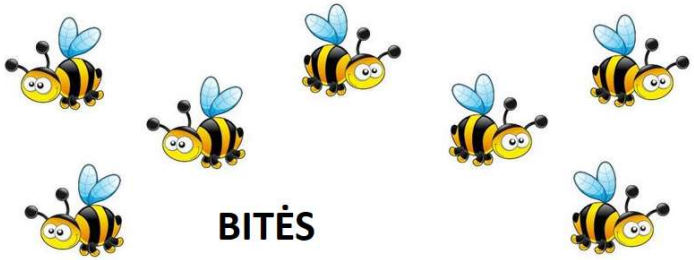

BEŽDŽIONĖS

5	4	3

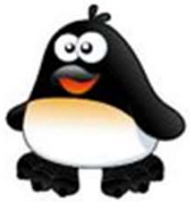

BITĖS

5	7	3

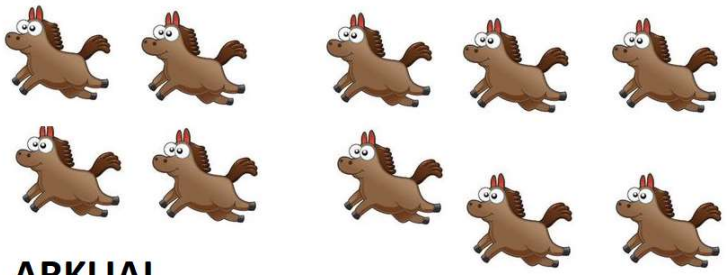

PINGVINAS

1	7	8

KIEK GYVŪNŲ MATAI?

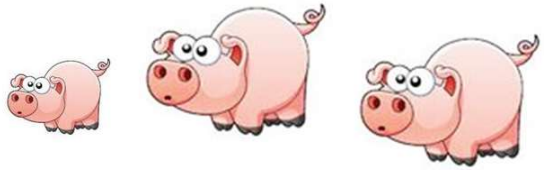

ARKLIAI

9	10	6

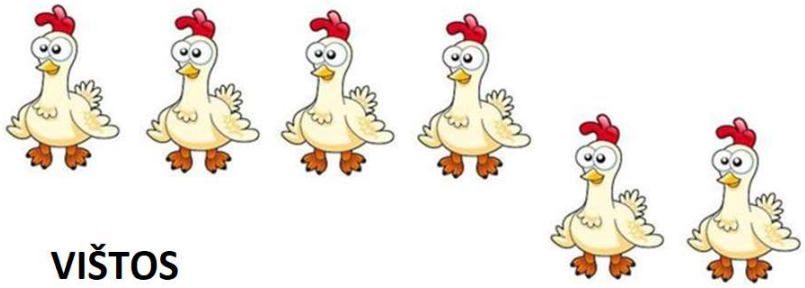

KIAULĖS

5	2	3

VIŠTOS

8	9	6

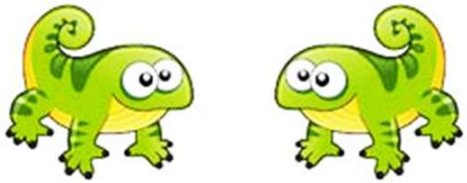

DRIEŽAI

7	5	2

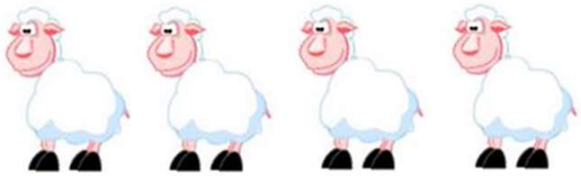

AVYS

4	5	8

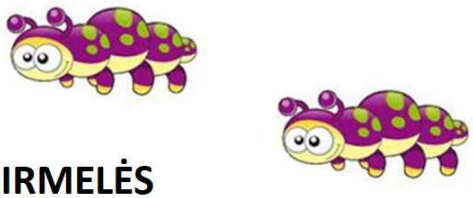

KIRMELĖS

6	2	3

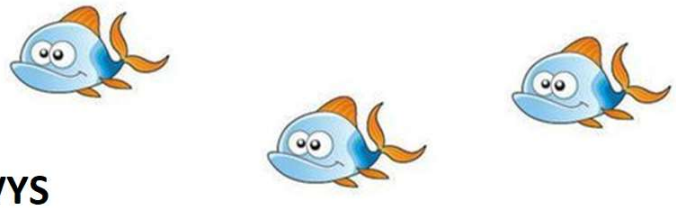

ŽUVYS

2	3	5

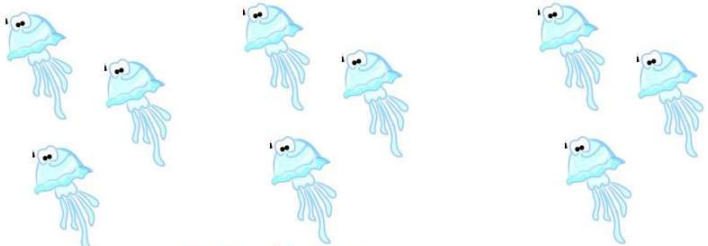

MEDŪZOS

7	9	8

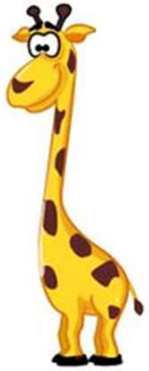

1

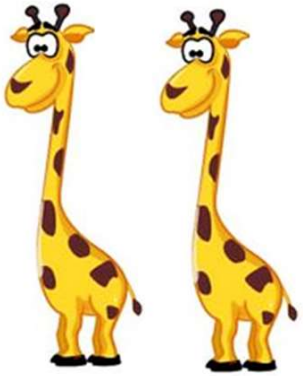

2

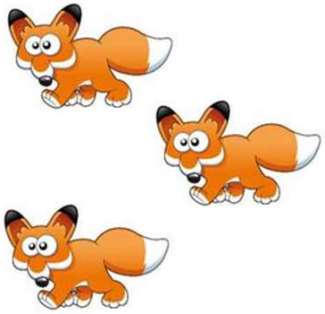

3

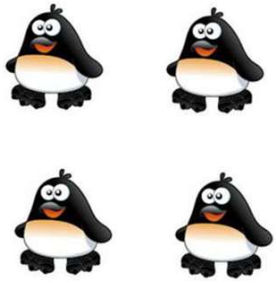

4

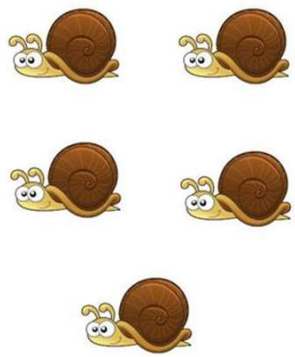

5

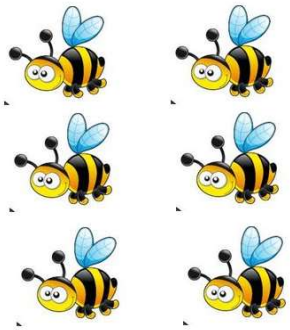

6

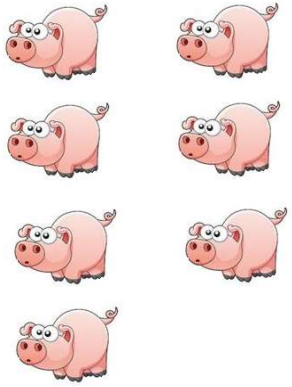

7

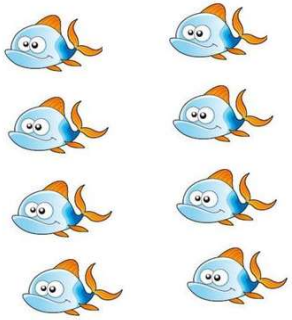

8

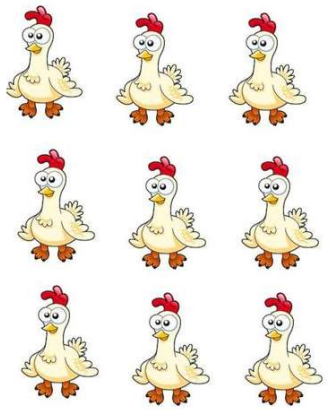

9

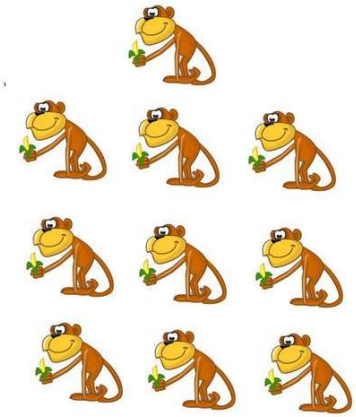

10