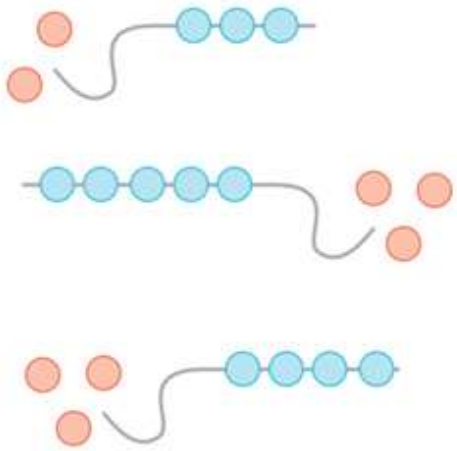

Kiek matai ? Kiek jų suverta? Kiek liko nesuvertų?

_ – _ = _

_ – _ = _

_ – _ = _

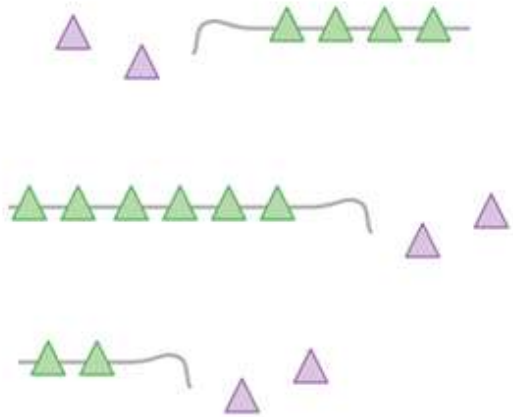

_ – _ = _

_ – _ = _

_ – _ = _

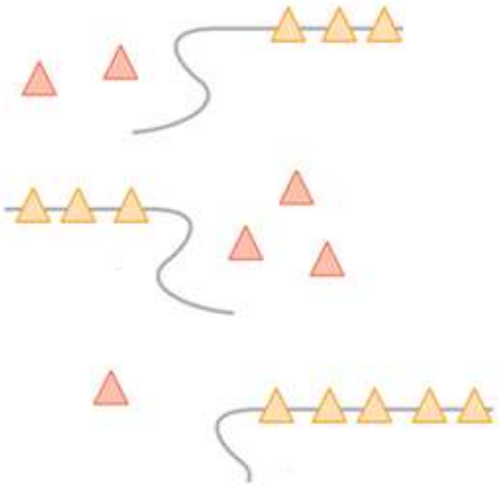

_ – _ = _

_ – _ = _

_ – _ = _

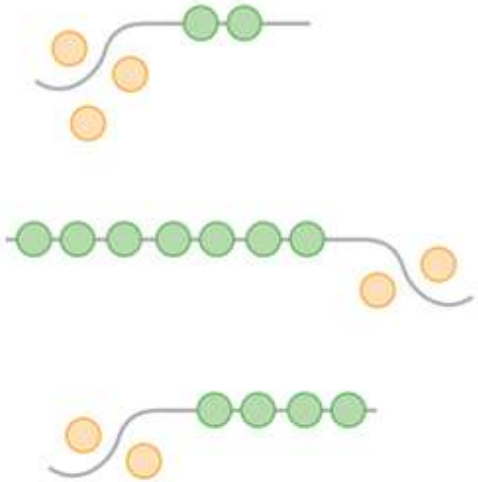

_ – _ = _

_ – _ = _

_ – _ = _